2021 EWPS Learning From Home – Stage 1 – Term 3, Week 6

All work can be done in your homework book or on paper. When you see this symbol, Seesaw take a picture of your work to send it to your teacher on Seesaw!

Session	Monday	Tuesday	Wednesday	Thursday	Friday
Morning Session 1 hour	**Phonics and Reading:** This week we are focusing on words that have the 'ir' sound. Unit 23. 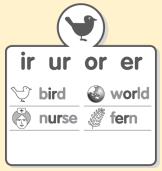 Watch: https://bit.ly/3l3BUpn Read the PDF book 'Worst Birthday Ever' that was sent separately on Seesaw. Complete the Worst Birthday Ever worksheets PDF, that were sent on Seesaw.	**Phonics:** Scroll down for today's activity. Picture Search! EXTRA: Fast Phonics lessons (through Reading Eggs) **Reading:** * 20 minute Reading Eggs or Eggs Express lesson * Record a few pages of yourself reading from the PM app or a book you have at home. Click this link for instructions https://bit.ly/2WXw7aT OPTIONAL:- Listen to a story: Stanley Paste https://bit.ly/3rEHLmn	**Phonics:** Scroll down for today's activity. Match It! EXTRA: Fast Phonics lessons (through Reading Eggs) **Reading:** * 20 minute Reading Eggs or Eggs Express lesson * Read two books/chapters from the PM reader app or a library book OPTIONAL:- Listen to a story: The Little Mouse https://bit.ly/3ydiZfA	**Phonics:** Log onto Soundwaves Kids and complete the interactive games for unit 23. **Reading:** * 20 minute Reading Eggs or Eggs Express lesson * **Read** a decodable text: Flyleaf free decodable readers OPTIONAL:- Listen to a story: Feathers https://bit.ly/3y9zidc	**Phonics:** Scroll down for today's activity - 'ir' worksheet **Reading:** * 20 minute Reading Eggs or Eggs Express lesson OPTIONAL:- Listen to a story: If I Was Prime Minister https://bit.ly/3i7WSBp
30 min break	Recess Break – eat some fruit or a snack, have a break and get some fresh air.				
Middle session 1 hour	**Writing: Sentences** **Watch:** *Simple and Compound Sentences* https://rb.gy/0b79vz	**Writing: Sentences** **Watch:** *Conjunctions tutorial* https://bit.ly/2WMo94f	**Writing: Sentences** **Watch:** *Conjunctions story* https://bit.ly/37dEcdf	**Writing: Sentences** **Watch:** *Conjunctions tutorial.* https://bit.ly/2TOshj7	**Handwriting:** Watch the video: https://bit.ly/3xhj2pr

	Your turn: Complete Monday Simple and Compound sentences writing task. **Extension:** Write 3 simple and 3 compound sentences. **Maths:** Stage 1 Volume & capacity Watch https://bit.ly/3i7Laqt Complete the Monday Volume and Capacity Sheet 1 and 2 below	**Your turn**: Complete Tuesday Conjunctions writing task **Extension:** Write your own compound sentences. **Maths:** Stage 1 Volume & capacity Watch https://bit.ly/3j0JTkg Complete the Tuesday Volume and Capacity Sheet 1 and 2 below	**Your turn:** Complete Wednesday conjunctions writing task **Extension:** Write your own compound sentences. **Maths:** Stage 1 Volume & capacity Watch https://bit.ly/2VeJEKe Complete the Wednesday Volume and Capacity Sheet 1 and 2 below	**Your turn:** Complete Thursday 'Fanboys' writing task. **Your turn:***Grammar Quiz - And But So Because* https://bit.ly/3ijsmo8 **Maths:** Stage 1 Volume & capacity Watch https://bit.ly/3xeyDFU Complete the Thursday Volume and Capacity Sheet 1 and 2 below	Scroll down and complete the 'C' handwriting pages. There are optional pages related to the sound of the week 'ir'. **Maths:** Complete the attached sheet - Friday Fun! You will need water or sand. Ask an adult for assistance to help you set up. Optional: Go online and complete 20 minutes of Maths Seeds lessons
60 min break	Lunch break – have some lunch, play a game, help around the house or get some fresh air.				
Afternoon session 1 hour	**Music:** How well do you know your Disney movies? Watch the clip and answer the music questions. https://bit.ly/2UPiav0 Instrument Impostors. Who are the impostors Among Us? You will need pencil and paper to write down your	**Science:** Work through the PUSH AND PULL Science PDF that we sent separately to complete this lesson. Optional extra: **STEM** activity Paper Chain Challenge see sheet below	**Health/Fitness:** Find some balls around your house.Eg. basketball, tennis ball, football etc. Choose a ball to throw in the air and count how many claps you can do before catching the ball. Can you increase the amount of claps? Try this with different sized balls. **Fitness - choose from:-**	**Creative Arts: ART** Birds on a wire- Print sheet below Do some texture rubbings on the 3 birds with coloured pencil or crayon to make each bird unique. Colour or water paint the background. When finished, trace the outline with a black texta. Use the black	Catch up on anything you need to finish. **ANYTIME EXTRAS and BRAIN BREAKS:** Tune into ABC TV Education at 10am each day for lots of interesting things: https://ab.co/3zMYMh1

	answers as you watch the clip. https://bit.ly/3f5CYFh		**Hopscotch** - draw a hopscotch on the ground and play a game. Watch the clip on how to play. https://bit.ly/376A5jk **The floor is lava!** Attempt the indoor workout https://bit.ly/2VfAMnA	texta to do the pupils in the eyes **Dance:** **Go Noodle** https://bit.ly/3i53pga	Listen to a podcast for kids! That's Incredible: https://bit.ly/3BQWiQe Story Hive Yoga https://bit.ly/3zLB5Fx

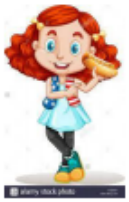

Decide if each sentence is a simple sentence or a compound sentence.

Write "S" for simple or "C" for compound next to each sentence.

_____ 1. The girl plays with her toy.

_____ 2. John is eating pizza, but Kate is eating a hotdog.

_____ 3. We like reading, and we like math.

_____ 4. You can run outside.

_____ 5. The book is blue.

_____ 6. Do you want to sing, or do you want to dance?

_____ 7. The cat sleeps on the floor.

Make one compound sentence using the two simple sentences.

8. I like to eat. I like to play. (and)

_____

_____

9. You can have a hamburger. You can have a hotdog. (or)

_____

_____

10. The dog is big. He is nice. (but)

_____

_____

_____

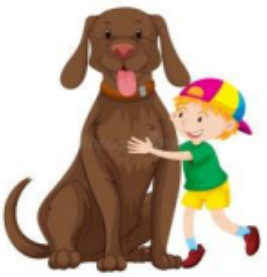

Volume and Capacity

Colour the item you would use to fill the bucket.

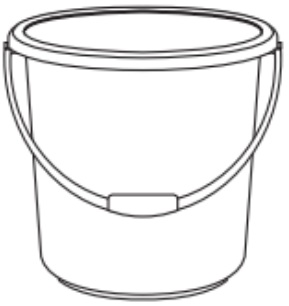

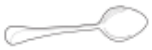

spoon

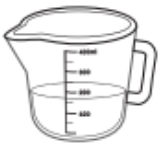

jug

Colour the item you would use to fill the cup.

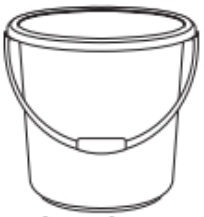

bucket

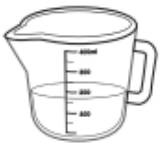

jug

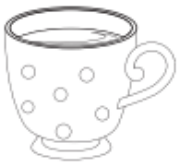

Colour the item you would use to fill the kettle.

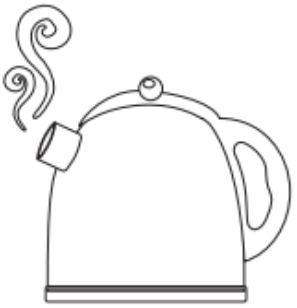

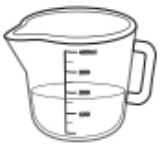

jug

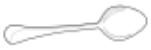

spoon

Colour the item you would use to fill the shakers.

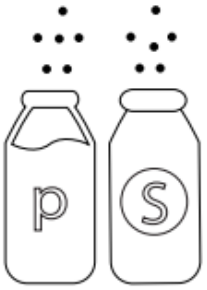

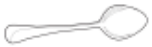

spoon

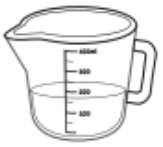

jug

Volume and Capacity

Colour the item you would use to fill the wheelbarrow.

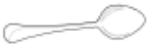

spoon

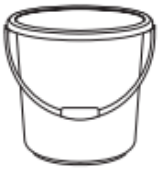

bucket

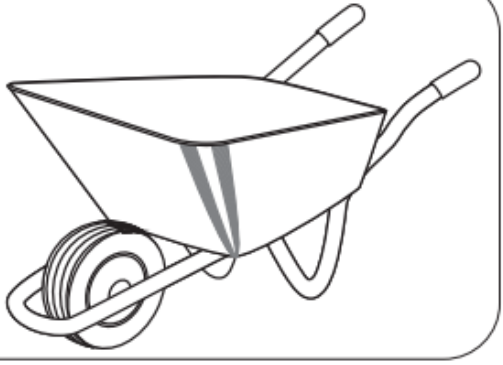

Colour the item you would use to fill the vase.

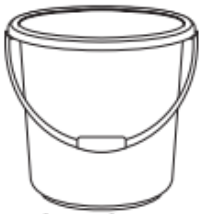

bucket

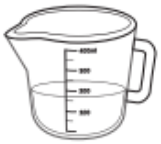

jug

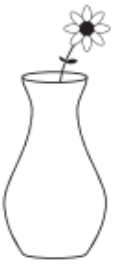

Colour the item you would use to fill the bucket.

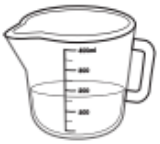

jug

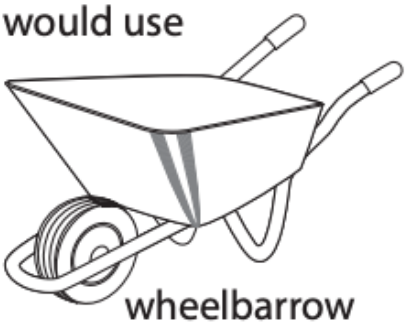

wheelbarrow

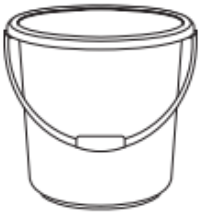

Colour the item you would use to fill the bowl.

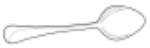

spoon

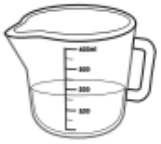

jug

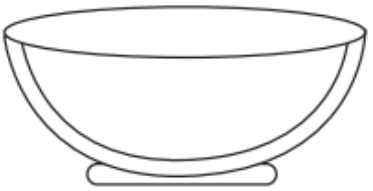

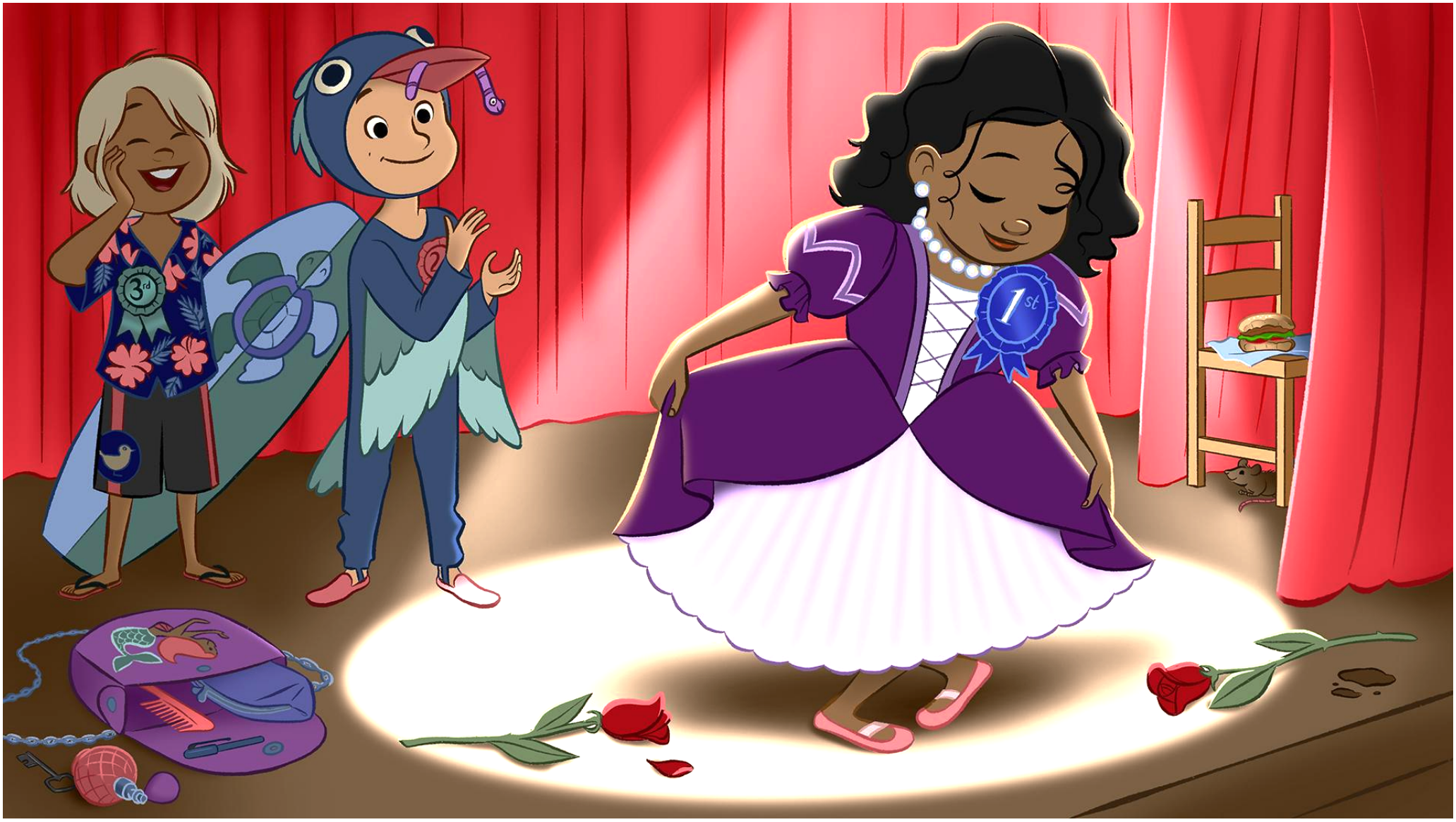

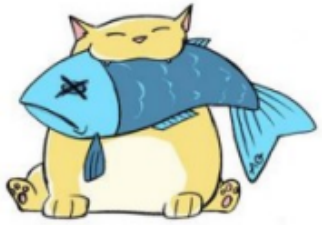

<u>TUESDAY</u> - Phonics Task - Picture Search - how many words can you find with the 'ir' sound? Remember, they may not be spelt with 'ir' but they make the sound 'ir.' For example: pearl

BECAUSE and SO

Positives and Negatives

- ***Complete the sentences below with 'because' or 'so' (remember to use a comma before 'so').***

1. My cat was hungry _____ it ate a fish. (because/,so)
2. I'm tired _____ I didn't sleep well last night. (because/,so)
3. Ella was sick last week _____ she saw a doctor. (because/,so)
4. I was late for school this morning _____ I overslept. (because/,so)
5. They weren't busy _____ they helped me. (because/,so)
6. I wasn't careful _____ I fell off my bicycle. (because/,so)
7. I was angry _____ I dropped and broke my toy. (because/,so)
8. I'm afraid of bees _____ they might sting me. (because/,so)
9. It was raining _____ I took my umbrella. (because/,so)
10. Jack was happy _____ he had a great time at the park. (because/,so)

Volume of models

UNIT 11

1 Build these objects from cubes then count the number used.

a 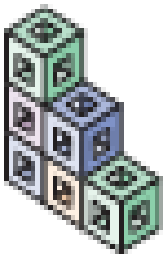

b 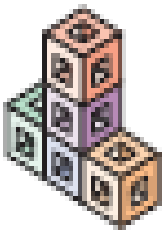

c 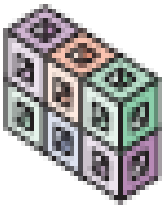

d 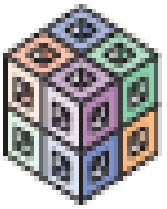

e 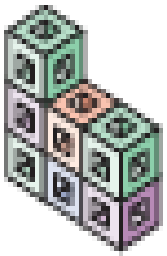

f 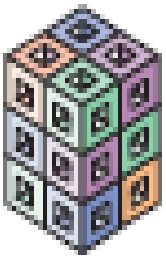

g 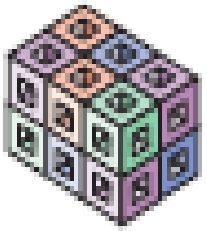

h 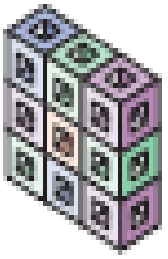

2

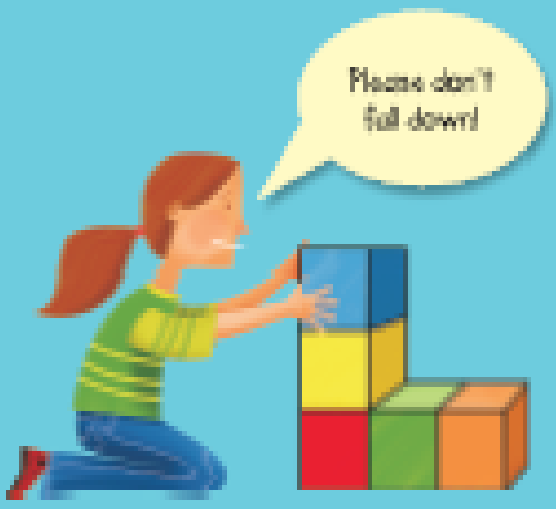

Make a tall stack out of blocks then draw it.

How many blocks were in your stack?

<u>TUESDAY</u> - Maths Volume and Capacity Sheet 2

Question 4 - Use any container and fill it with smaller objects. Eg: in a yoghurt container put lego, counters, or rocks/pebbles.

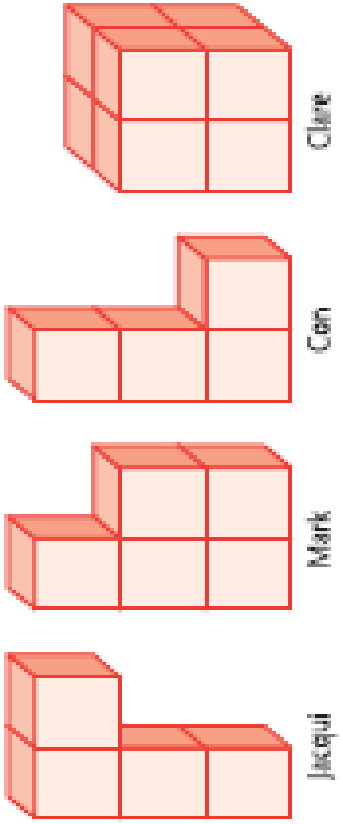

Four children in Ms Rixon's class built models.

1. Which two models take up the same amount of space? _____

2. Who has the model that takes up the most space? _____

3. Who has a model that used five blocks? _____

4.

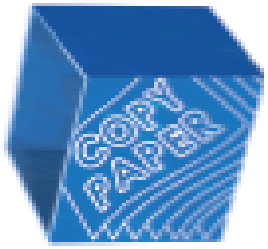

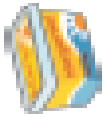

Collect these items, then estimate before counting how many margarine containers will fit in the box.

Estimate ☐

Count ☐

Paper Chain STEM Challenge

Challenge:

Using a single piece of paper, make the longest chain possible in the given amount of time.

Materials:

- One Piece of Construction Paper
- Scissors
- Tape

Instructions:

Using only the materials provided, work by yourself or with a group to make the longest paper chain.

You can only use one sheet of paper, so take your time and plan your paper chain carefully.

You have **10** minutes to complete the chain.

When your time is up, lay the paper chains next to one another to determine the longest paper chain.

Extend the Activity: Measure each paper chain. Put each paper chain end to end. Measure the total length of all of the chains.

© Little Bins for Little Hands

WEDNESDAY - Phonics Task - Match the Word to the Clue - cut out these words and match them to the clues on the next page. Glue into your book.

BLM GM77 2 GM76 2 GM77 **Match Up**: Words to Clues

2 GM77 animal with feathers	2 GM77 after second	2 GM77 flat round shape
2 GM77 a colour	2 GM77 is the winner	2 GM77 a plant
2 GM77 group of cattle	2 GM77 three tens	2 GM77 opposite of *late*
2 GM77 long, thin animal	2 GM77 boy and _____	2 GM77 our Earth

Sound Waves 2 Blackline Masters © Barbara Murray and Terri Watson 2011 Firefly Education

ISBN 978 1 74135 150 7

WEDNESDAY - **Phonics Task** - after you have matched the clue and word in your books, choose 3 words and write interesting sentences. (YEAR 1)
5 SENTENCES (YEAR 2)

BLM GM76 2 GM76 2 GM77 **Match Up**: Words to Clues

2 GM76 bird	2 GM76 thirty
2 GM76 herd	2 GM76 first
2 GM76 purple	2 GM76 world
2 GM76 fern	2 GM76 third
2 GM76 worm	2 GM76 early
2 GM76 circle	2 GM76 girl

Sound Waves 2 Black Line Masters © Barbara Murray and Terri Watson 2011 Fireflu Education
ISBN 978 1 74135 150

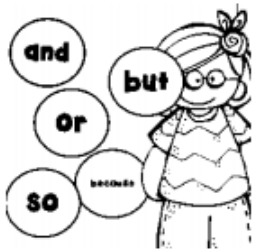

WEDNESDAY - **Writing - Complete the sentences**

Conjunctions - *Complete the sentences*

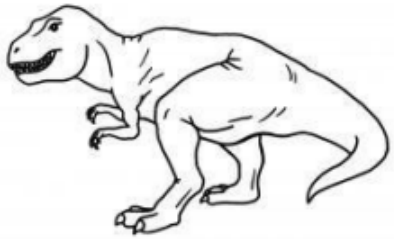

1. They went to the museum **and** _____.

2. The T-Rex is fierce **but** _____.

3. My bones get strong **because** _____.

4. I did my homework **so** _____.

5. Joe plays football on Mondays **and** _____.

6. The storm is very strong **but** _____.

7. That girl is crying **because** _____.

8. The weather is very hot **so** _____.

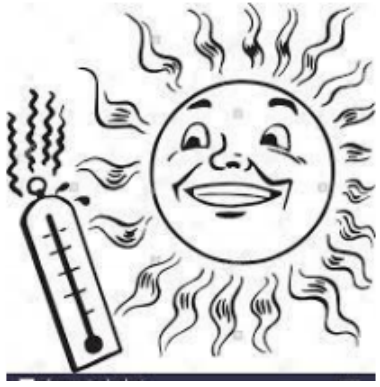

Filling containers

UNIT 4

1

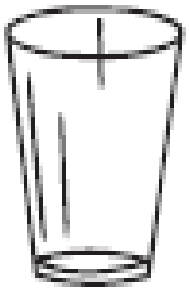

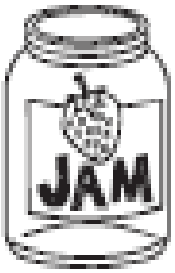

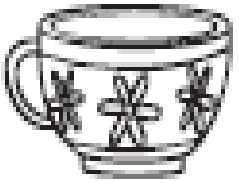

Collect a plastic cup, jar and teacup like the ones below.
Pour water from one to another to find out which one holds the most. Colour the one that holds the most.

2

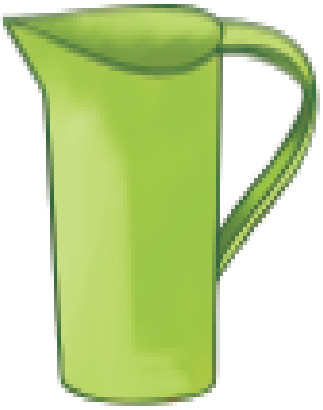

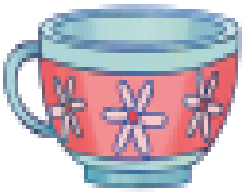

Estimate and then count how many cupfuls of water you need to fill a plastic jug.

My estimate is ☐ cupfuls.

I used ☐ cupfuls.

3

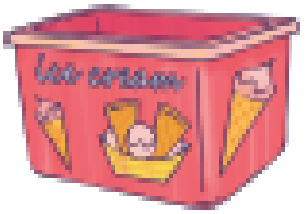

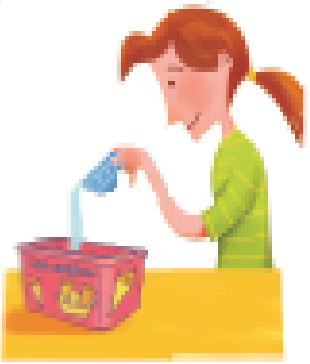

Estimate and then count how many cupfuls of water you will need to fill an ice-cream container.

My estimate is ☐ cupfuls.

I used ☐ cupfuls.

Capacity

Capacity is the amount a container will hold.

1.

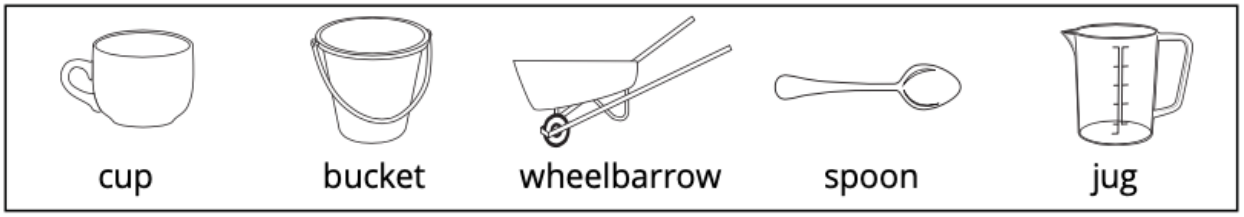

Circle the object below with the smallest capacity.

2.

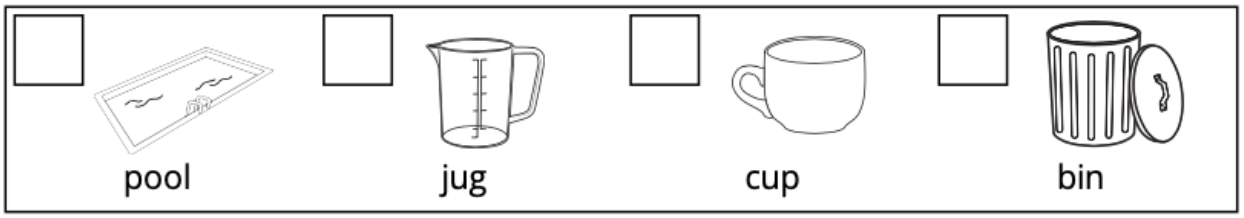

Number the objects below in descending order. Write a 1 beside the object with the largest capacity, through to a 4 for the smallest capacity.

3.

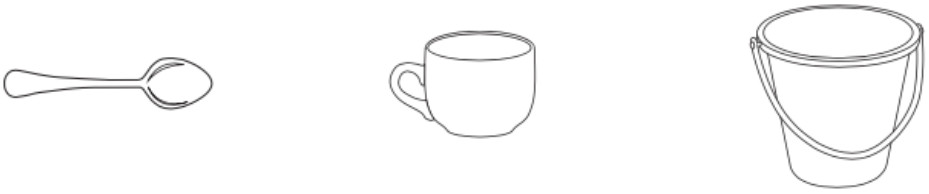

Circle the best object to fill a jug with water. Explain why.

4.

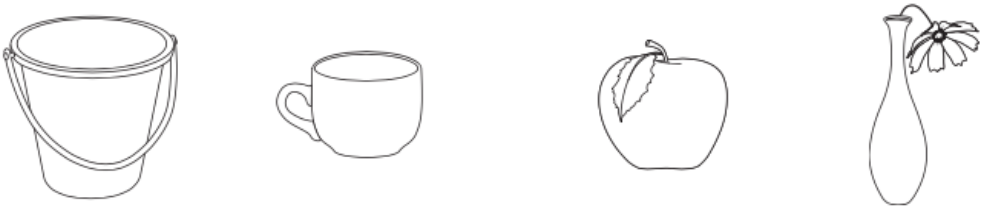

Circle the object below that would hold 0 cups of water.

Compound Sentences & Conjunctions

Use one of the conjunctions to complete the following sentences.
Circle the conjunction that you used!

for	and	nor	but	or	yet	so
F	A	N	B	O	Y	S

It was raining outside _____

_____

Mum tucked us into bed _____

_____

The children wore their dirty boots inside the house _____

_____

_____

Sandy does not like to play basketball _____

_____

_____

Volume and Capacity

Number the items from smallest to biggest (ascending order).

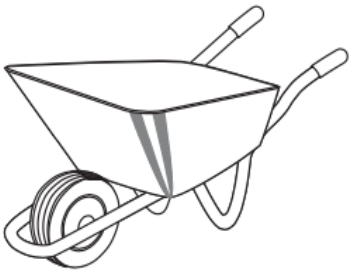
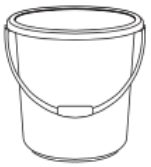
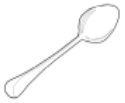
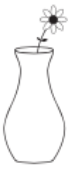

☐ wheelbarrow ☐ bucket ☐ spoon ☐ vase

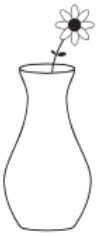
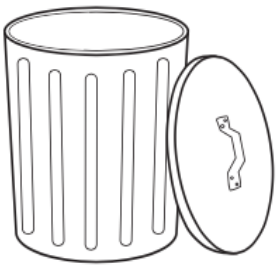
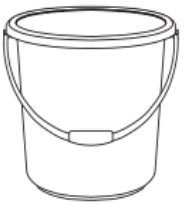
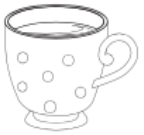

☐ vase ☐ trashcan ☐ bucket ☐ cup

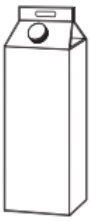
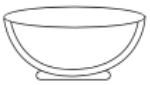
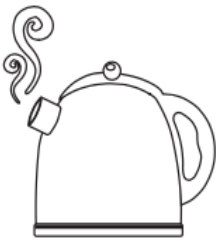
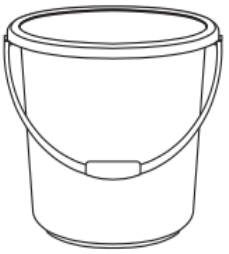

☐ carton ☐ bowl ☐ kettle ☐ bucket

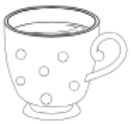
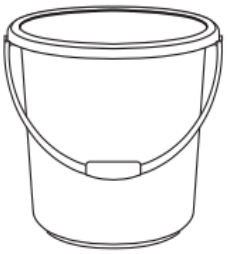
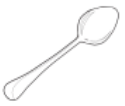
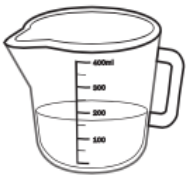

☐ cup ☐ bucket ☐ spoon ☐ jug

Volume and Capacity

Number the items from smallest to biggest (ascending order).

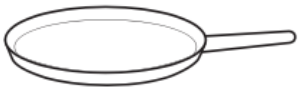
☐ frypan

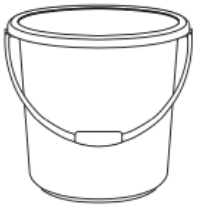
☐ bucket

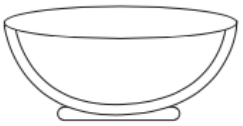
☐ bowl

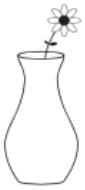
☐ vase

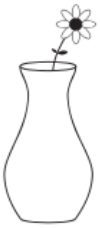
☐ vase

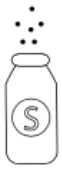
☐ salt shaker

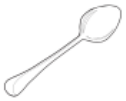
☐ spoon

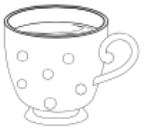
☐ cup

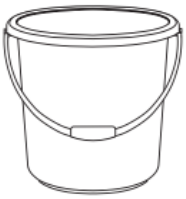
☐ bucket

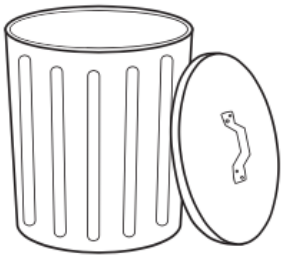
☐ trashcan

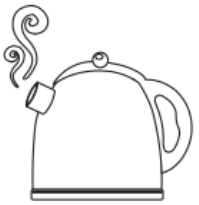
☐ kettle

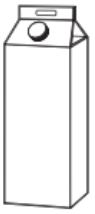
☐ carton

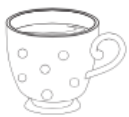
☐ cup

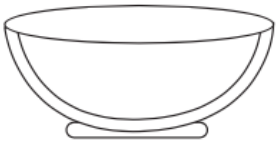
☐ bowl

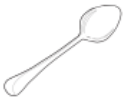
☐ spoon

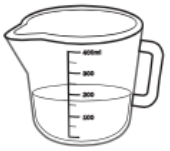
☐ jug

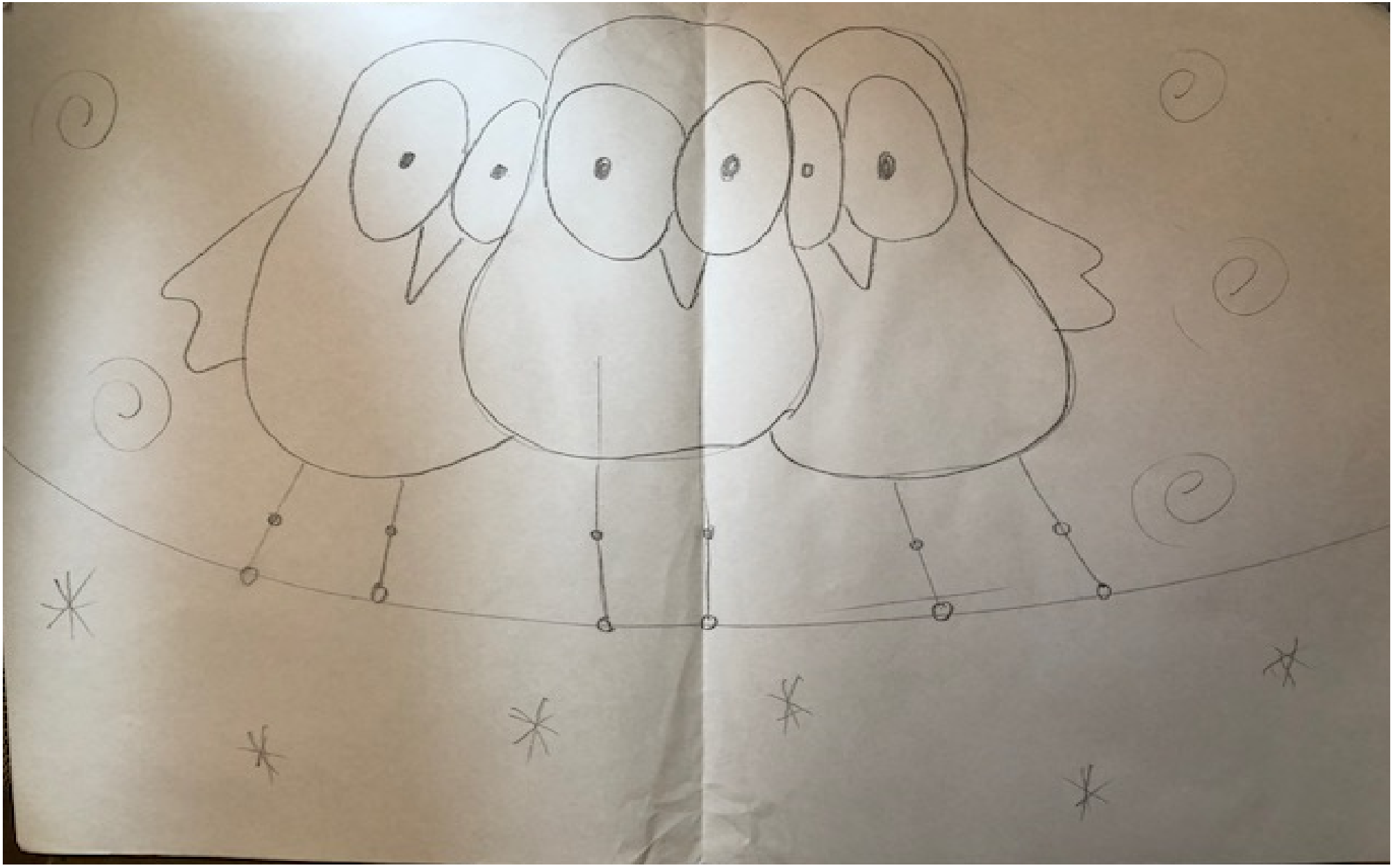

<u>THURSDAY</u> - Art

FRIDAY - Phonics Task

Phonics – Worksheet

Name: _____ **Date:** _____

ir

In the word search below, find the 'ir' words listed at the bottom.

g	d	b	i	r	d	s	m
t	e	w	u	j	k	t	b
h	v	c	n	t	y	i	o
i	x	z	c	h	i	r	p
r	t	l	s	i	n	b	l
s	e	g	i	r	l	s	h
t	m	o	j	d	i	f	a
y	r	s	b	u	f	g	e

birds stir third chirp girls thirsty

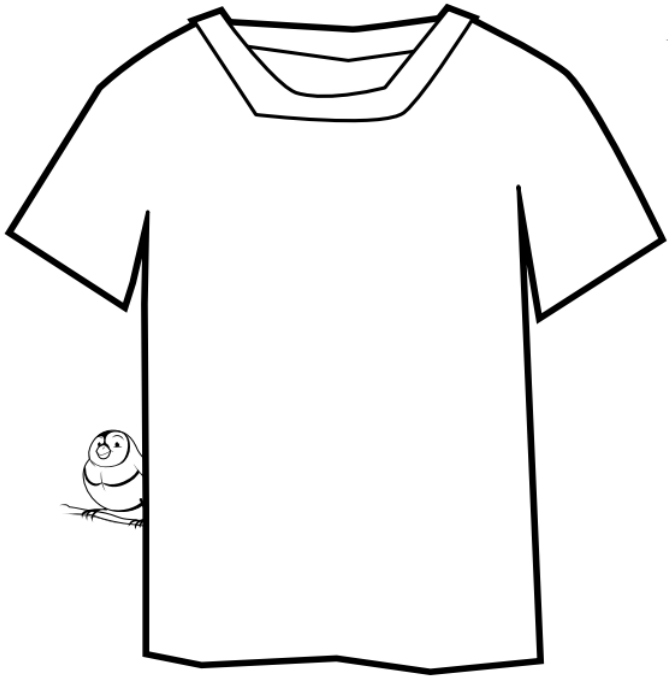

Draw your own T-shirt design that includes something with 'ir' in its name.

PHONICS

Find 5 birds hidden on this page.

teachstarter

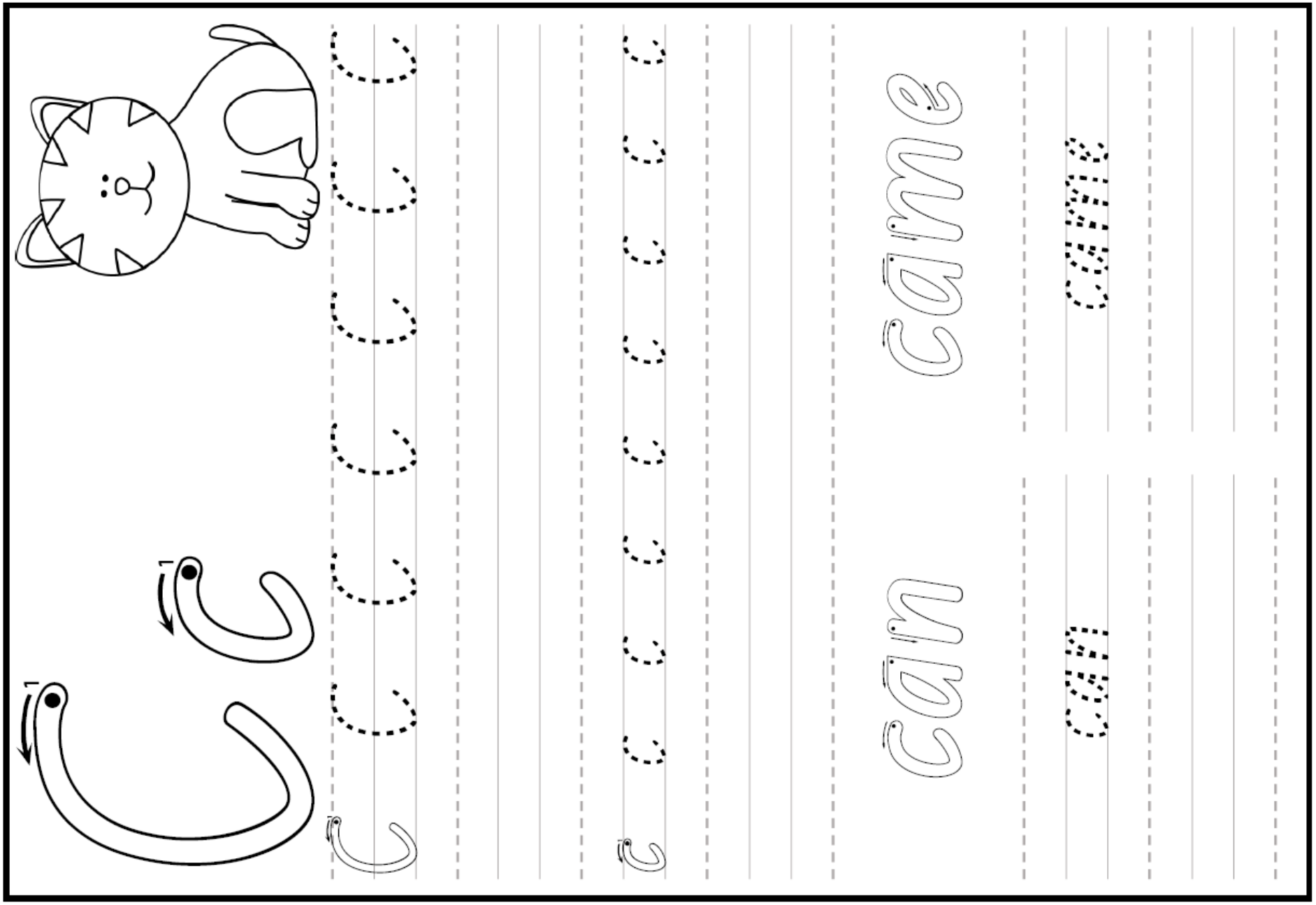

<u>FRIDAY</u> - Handwriting

The clever cow

crept quietly to

eat some crunchy

hay.

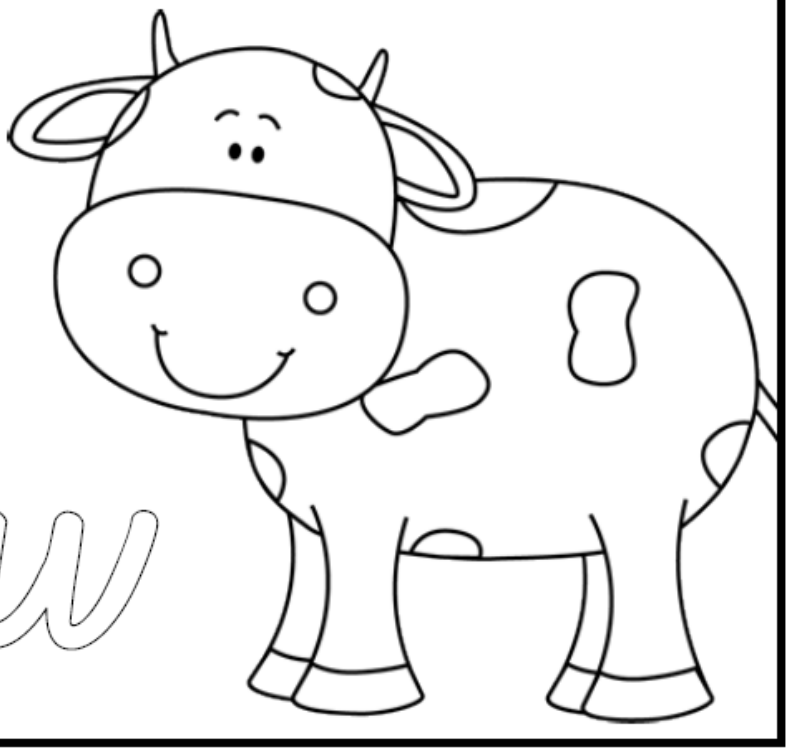

cow

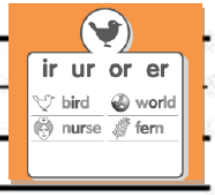

List Words

her

stir

girl

bird

fur

turn

hurt

surf

first

third

thirty

thirteen

were

work

word

circle

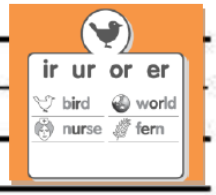

Extension Words

birthday	learn
burnt	nurse
certain	purple
circus	purse
early	Thursday
earth	turned
furniture	weren't
heard	world

FRIDAY FUN!

Learning goal: To use a cup to measure the capacity of different containers.

Find a selection of containers from around the house. You will need 5 different containers and one cup.

Containers could include – bucket, saucepan, kitchen containers, empty plastic bottles etc.

Write the name (or draw a picture) of each container down the first column.

First, estimate (guess) how many cups of water/sand it may take to fill each container.

Then, measure how many actual cups it takes to fill the container.

Container	Estimate	Actual

Can you order the containers from least capacity to largest capacity?

1. _____ 2. _____ 3. _____

4. _____ 5. _____